OG0-023 Q&As

ArchiMate 2 Combined Part 1 and 2 Examination

Pass The Open Group OG0-023 Exam with 100% Guarantee

Free Download Real Questions & Answers **PDF** and **VCE** file from:

https://www.pass4lead.com/og0-023.html

100% Passing Guarantee
100% Money Back Assurance

Following Questions and Answers are all new published by The Open Group Official Exam Center

Instant Download After Purchase
100% Money Back Guarantee
365 Days Free Update
800,000+ Satisfied Customers

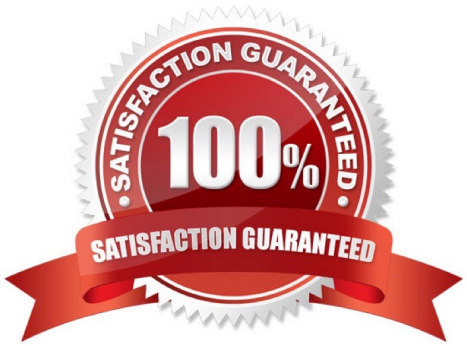

QUESTION 1

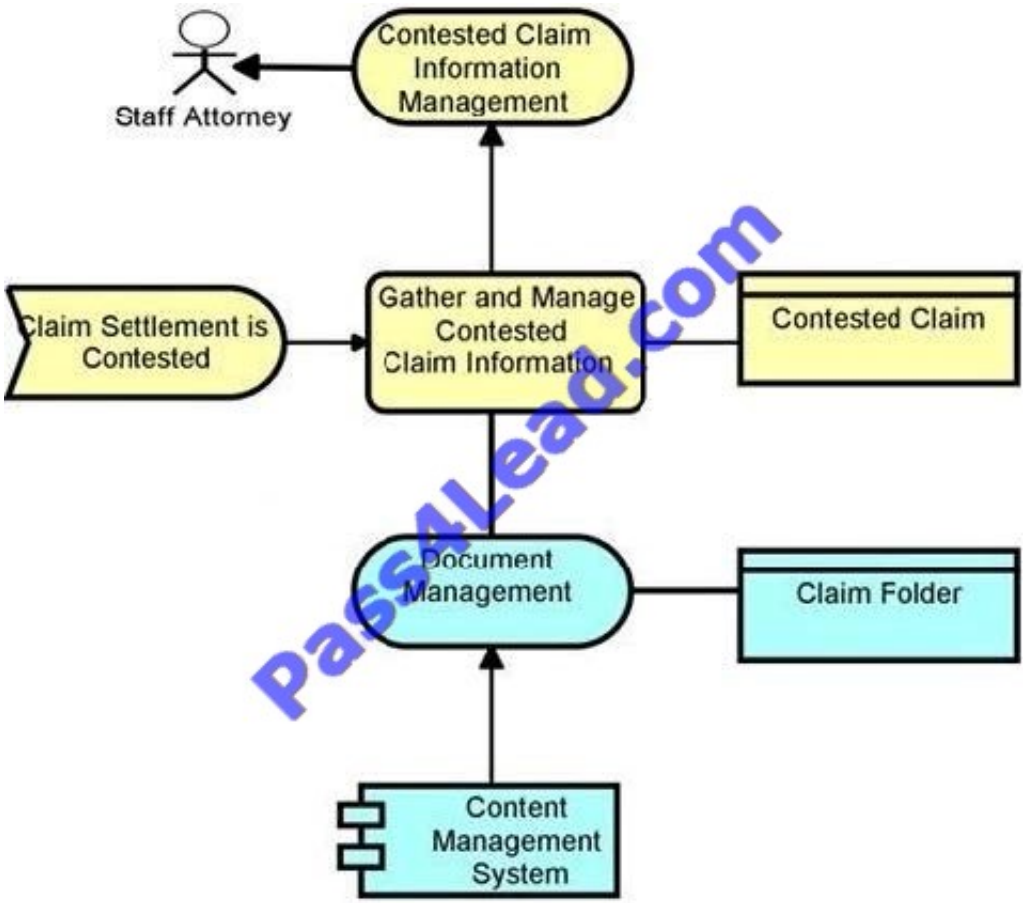

Consider the following diagram, which conforms to a standard ArchiMate viewpoint that uses a simplified notation:

To which standard ArchiMate viewpoint does this diagram conform?

A. Elementary viewpoint

B. Introductory viewpoint

C. Coherence viewpoint

D. Deciding viewpoint

Correct Answer: B

QUESTION 2

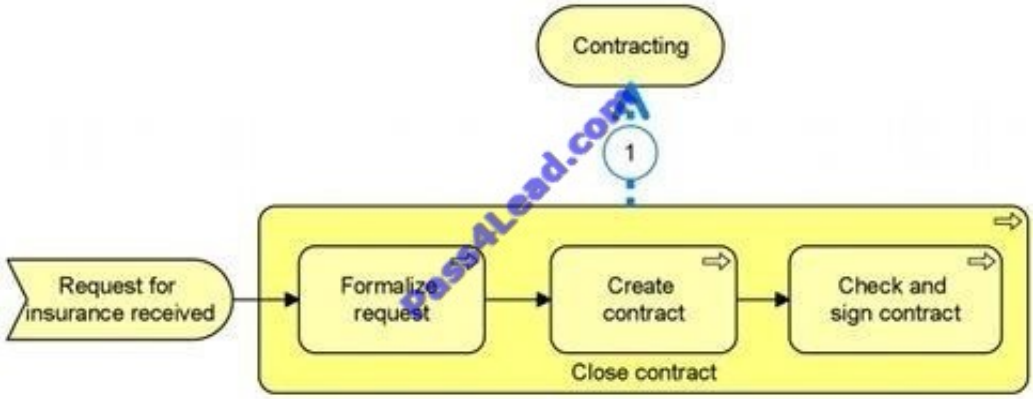

Consider the following diagram which shows the service Contracting that is delivered by the business process Close contract.

What is the most appropriate ArchiMate relationship to be used for (1)?

A. Assignment

B. Realization

C. Aggregation

D. Used by

Correct Answer: B

QUESTION 3

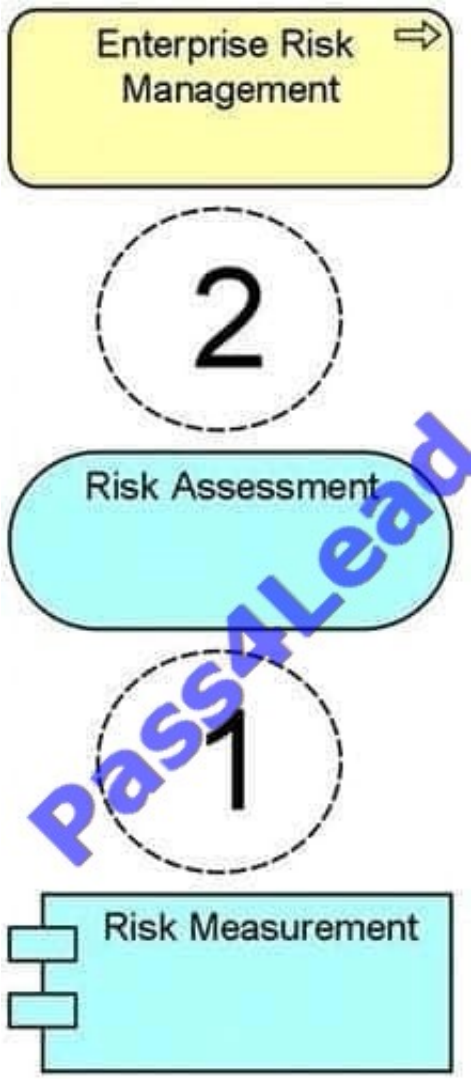

ArchiSurance, a Risk Assessment service provided by a Risk Measurement application enables actuaries to assess and mitigate financial risks as part of the Enterprise Risk Management process.

Which combination of relationships, when added to this diagram, would best represent this situation?

A. 1. Realization and 2. Assignment

B. 1. Used by and 2. Realization

C. 1.Realization and 2. Realization

D. 1. Realization and 2. Used By

Correct Answer: D

QUESTION 4

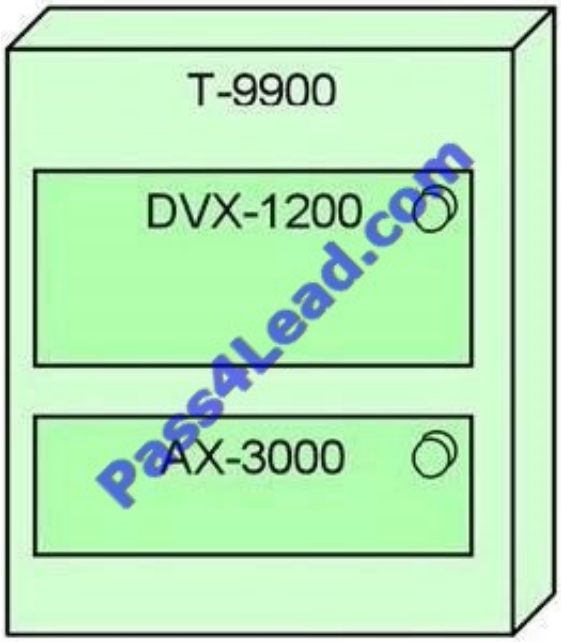

The diagram below shows key elements of the configuration of ArchiSurance\\'s newest and most powerful high-end server, which is a model T-9900:

Which of the following descriptions of the configuration is most consistent with the diagram?

A. The T-9900 is fitted with a DVX-1200 cooling system and AX-3000 onboard disk array

B. The T-9900 is running PRO-FIT\\'s custom, internally-developed DVX-1200 software for enterprise risk analysis and is fitted with an AX-3000 onboard disk array

C. The T-9900 node is running DVX-1200 middleware and the AX-3000 operating system software

D. The T-9900 is an assembly of DVX-1200 processing units and AX-3000 high-speed memory arrays

Correct Answer: C

QUESTION 5

The Application Co-operation viewpoint describes the relationships between application components in terms of the information flows between them, or in terms of the services they offer and use.

Which of the following concepts cannot be used in an Application Co-operation view?

A. Business object

B. Location

C. Application interface D. Data object

Correct Answer: A

OG0-023 PDF Dumps OG0-023 VCE Dumps OG0-023 Exam Questions

To Read the Whole Q&As, please purchase the Complete Version from Our website.

Try our product !

100% Guaranteed Success
100% Money Back Guarantee
365 Days Free Update
Instant Download After Purchase
24x7 Customer Support
Average 99.9% Success Rate
More than 800,000 Satisfied Customers Worldwide
Multi-Platform capabilities - Windows, Mac, Android, iPhone, iPod, iPad, Kindle

We provide exam PDF and VCE of Cisco, Microsoft, IBM, CompTIA, Oracle and other IT Certifications.
You can view Vendor list of All Certification Exams offered:

https://www.pass4lead.com/allproducts

Need Help

Please provide as much detail as possible so we can best assist you.
To update a previously submitted ticket:

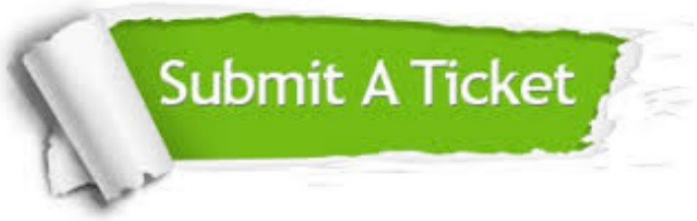

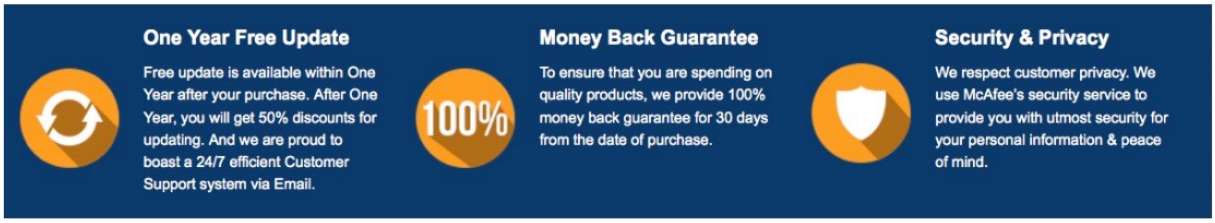

Any charges made through this site will appear as Global Simulators Limited.
All trademarks are the property of their respective owners.
Copyright © pass4lead, All Rights Reserved.