ASVAB-SECTION-9 Q&As

ASVAB Section Nine : Assembling Objects

Pass ASVAB ASVAB-SECTION-9 Exam with 100% Guarantee

Free Download Real Questions & Answers **PDF** and **VCE** file from:

https://www.pass2lead.com/asvab-section-9.html

100% Passing Guarantee
100% Money Back Assurance

Following Questions and Answers are all new published by ASVAB Official Exam Center

Instant Download After Purchase
100% Money Back Guarantee
365 Days Free Update
800,000+ Satisfied Customers

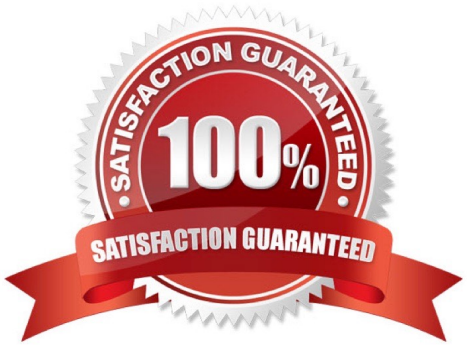

QUESTION 1

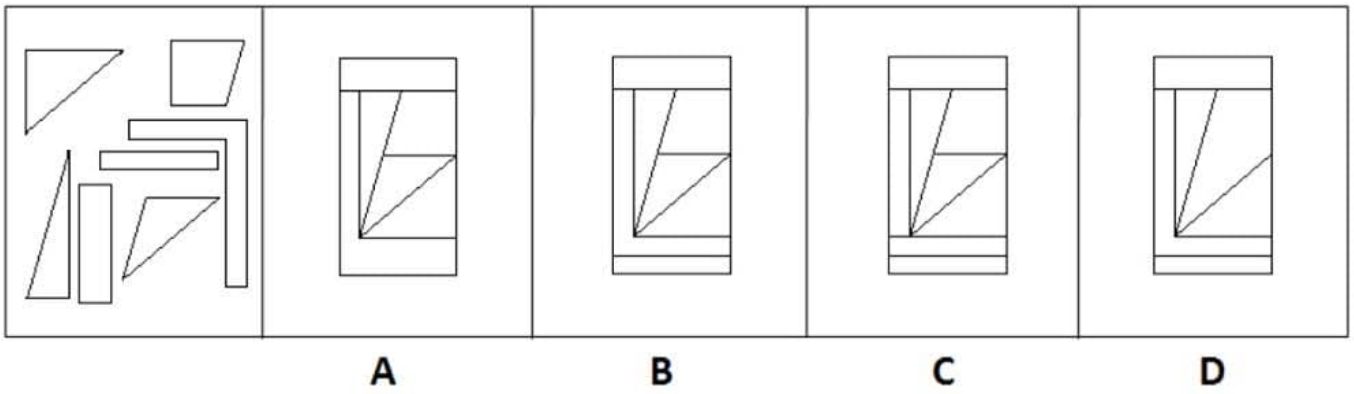

A. Option A

B. Option B

C. Option C

D. Option D

Correct Answer: B

QUESTION 2

Determine which of the choices best solves the problem shown in the first picture. The problem is presented in the first drawing and the remaining four drawings are possible solutions.

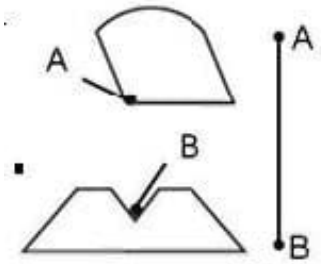

○ (A)

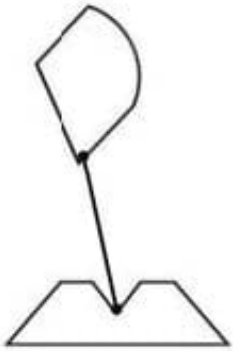

○ (B)

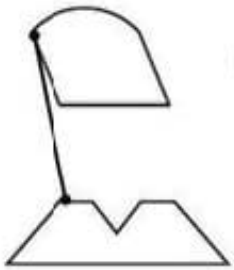

○ (C)

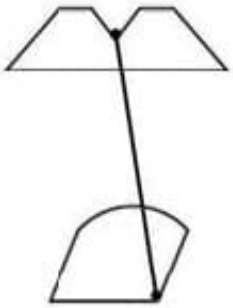

○ (D)

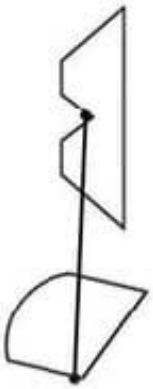

A. Option A

B. Option B

C. Option C

D. Option D

Correct Answer: C

QUESTION 3

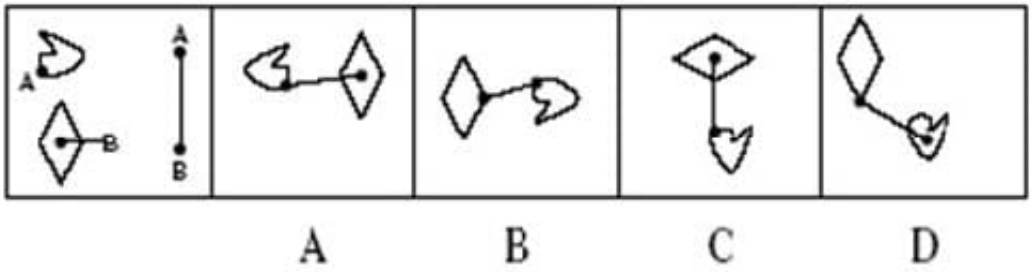

Determine which of the choices best solves the problem shown in the first picture. The problem is presented in the first drawing and the remaining four drawings are possible solutions.

A. Option A

B. Option B

C. Option C

D. Option D

Correct Answer: C

QUESTION 4

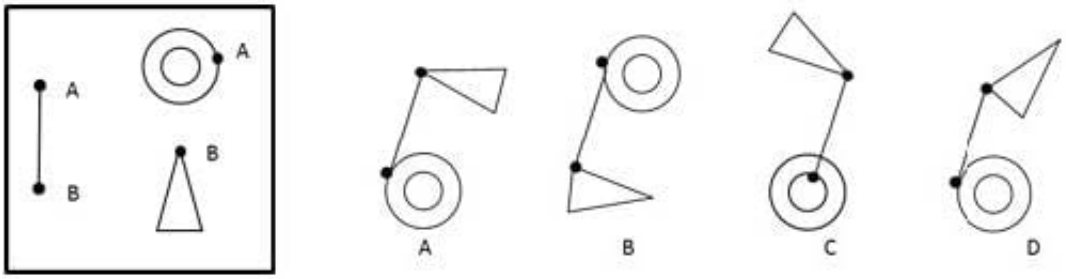

Which figure best shows how the objects in the left box will touch if the letters for each object are matched?

A. Option A

B. Option B

C. Option C

D. Option D

Correct Answer: A

QUESTION 5

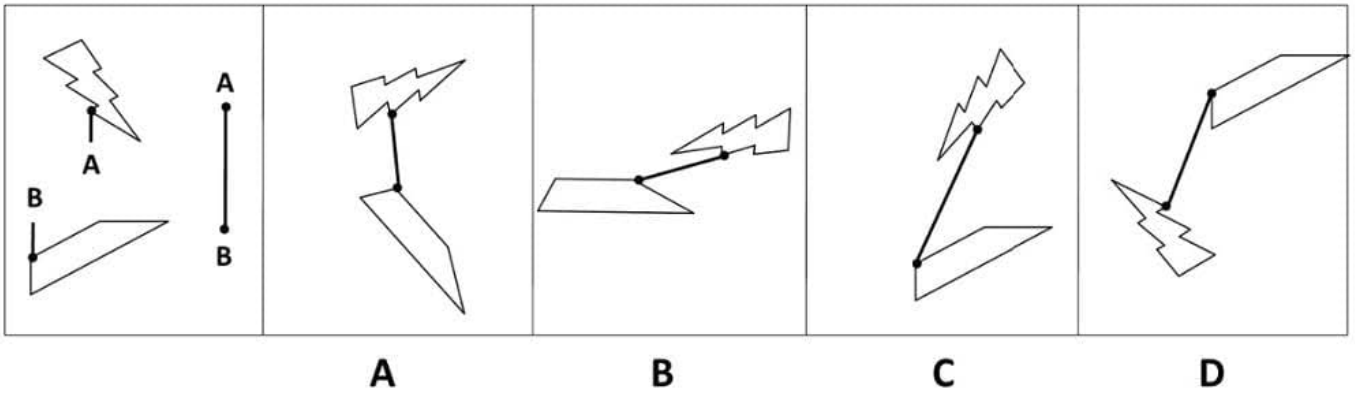

Which of these images best solves the problem in the first picture?

A. Option A

B. Option B

C. Option C

D. Option D

Correct Answer: D

QUESTION 6

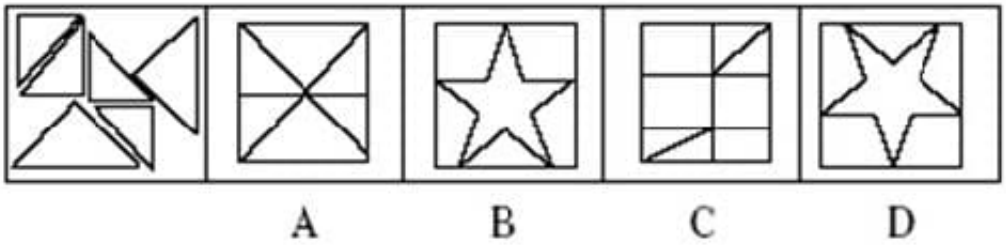

Determine which of the choices best solves the problem shown in the first picture. The problem is presented in the first drawing and the remaining four drawings are possible solutions.

A. Option A

B. Option B

C. Option C

D. Option D

Correct Answer: A

QUESTION 7

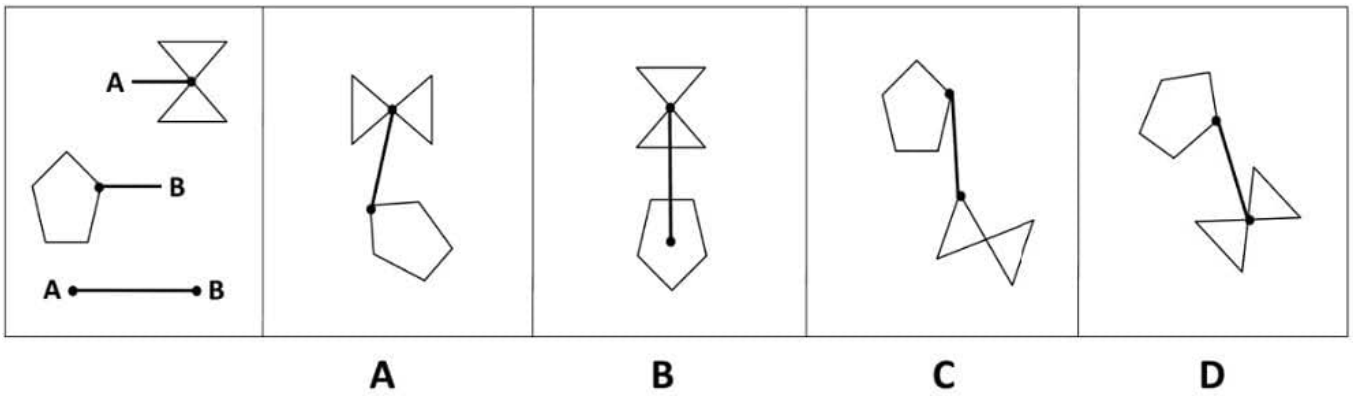

Which of these images best solves the problem in the first picture?

A. Option A

B. Option B

C. Option C

D. Option D

Correct Answer: D

QUESTION 8

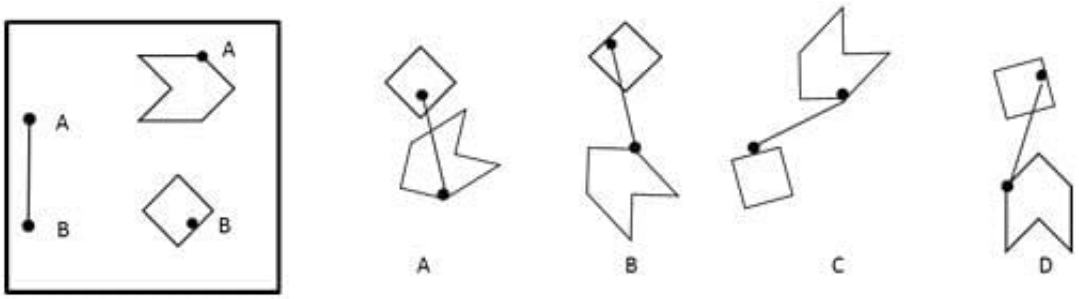

Which figure best shows how the objects in the left box will touch if the letters for each object are matched?

A. Option A

B. Option B

C. Option C

D. Option D

Correct Answer: D

QUESTION 9

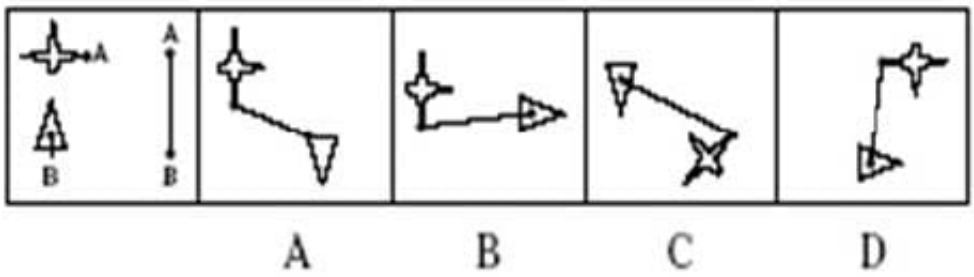

Determine which of the choices best solves the problem shown in the first picture. The problem is presented in the first drawing and the remaining four drawings are possible solutions.

A. Option A

B. Option B

C. Option C

D. Option D

Correct Answer: B

QUESTION 10

Determine which of the choices best solves the problem shown in the first picture. The problem is presented in the first drawing and the remaining four drawings are possible solutions.

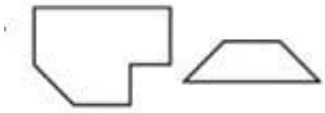

(A)

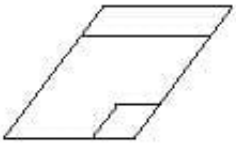

(B)

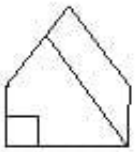

(C)

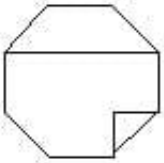

(D)

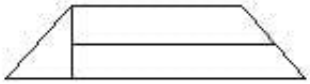

A. Option A

B. Option B

C. Option C

D. Option D

Correct Answer: C

QUESTION 11

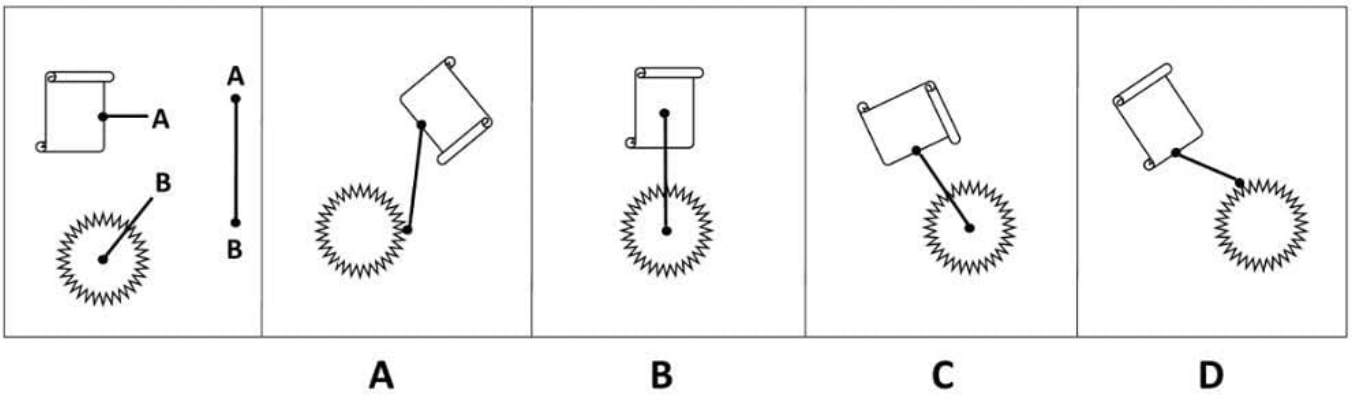

Which of these images best solves the problem in the first picture?

A. Option A

B. Option B

C. Option C

D. Option D

Correct Answer: C

QUESTION 12

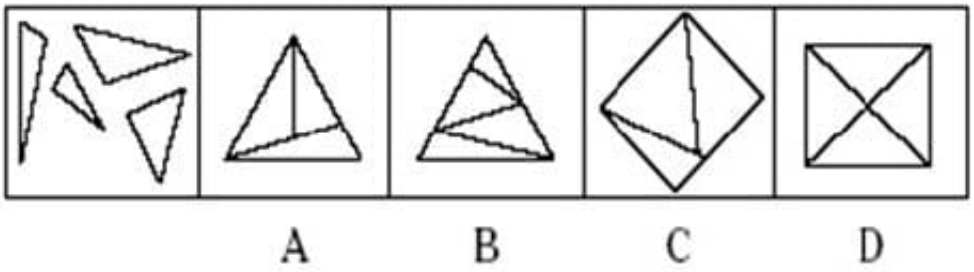

Determine which of the choices best solves the problem shown in the first picture. The problem is presented in the first drawing and the remaining four drawings are possible solutions.

A. Option A

B. Option B

C. Option C

D. Option D

Correct Answer: B

QUESTION 13

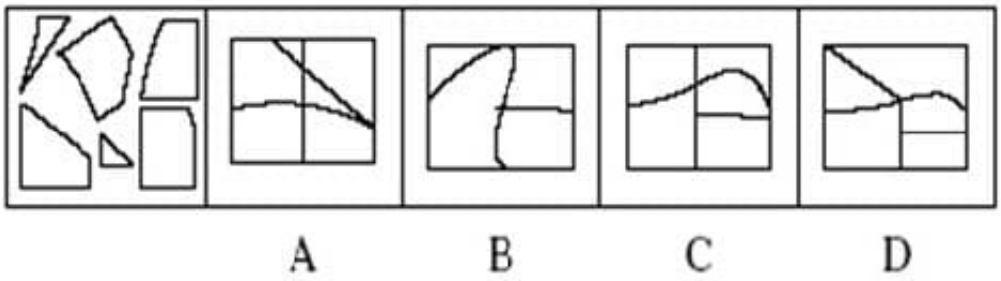

Determine which of the choices best solves the problem shown in the first picture. The problem is presented in the first drawing and the remaining four drawings are possible solutions.

A. Option A

B. Option B

C. Option C

D. Option D

Correct Answer: A

QUESTION 14

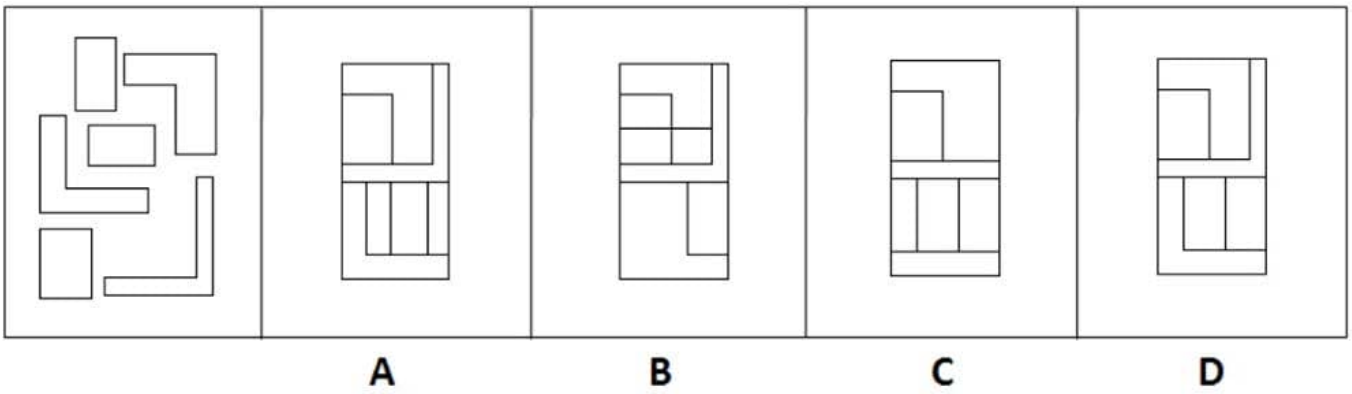

Which of these images best solves the problem in the first picture?

A. Option A

B. Option B

C. Option C

D. Option D

Correct Answer: D

QUESTION 15

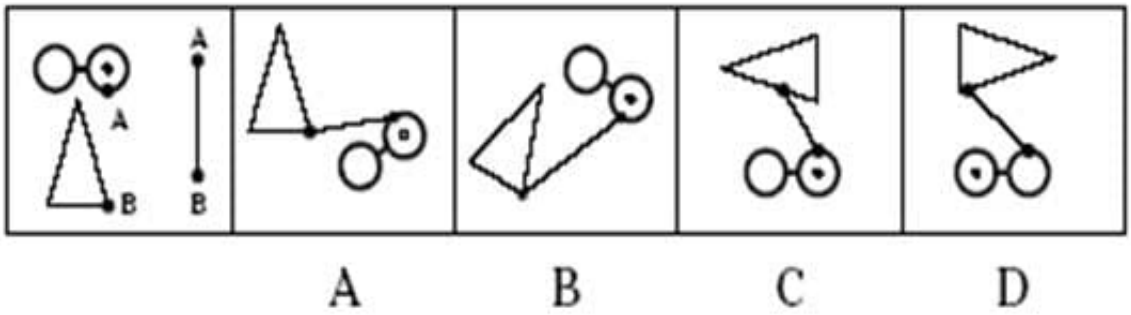

Determine which of the choices best solves the problem shown in the first picture. The problem is presented in the first drawing and the remaining four drawings are possible solutions.

A. Option A

B. Option B

C. Option C

D. Option D

Correct Answer: B

ASVAB-SECTION-9 PDF Dumps
ASVAB-SECTION-9 VCE Dumps
ASVAB-SECTION-9 Braindumps